Complete each of the following:

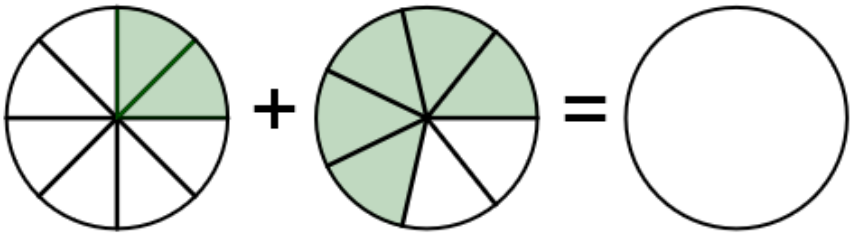

$$\frac{2}{8} + \frac{5}{7} =$$

1.

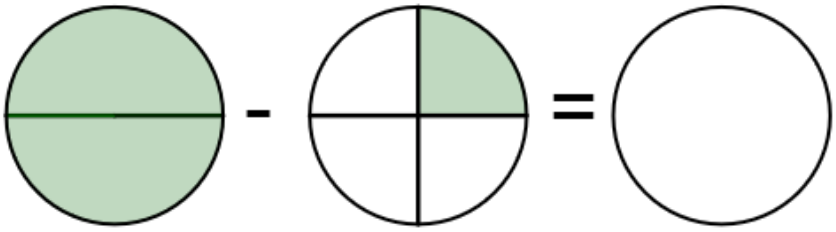

$$\frac{2}{2} - \frac{1}{4} =$$

2.

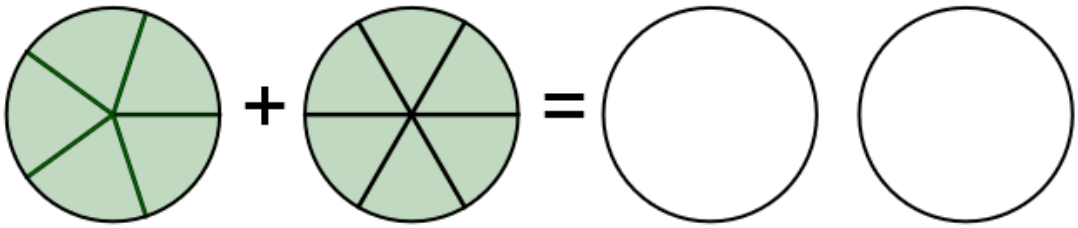

$$\frac{5}{5} + \frac{6}{6} =$$

3.

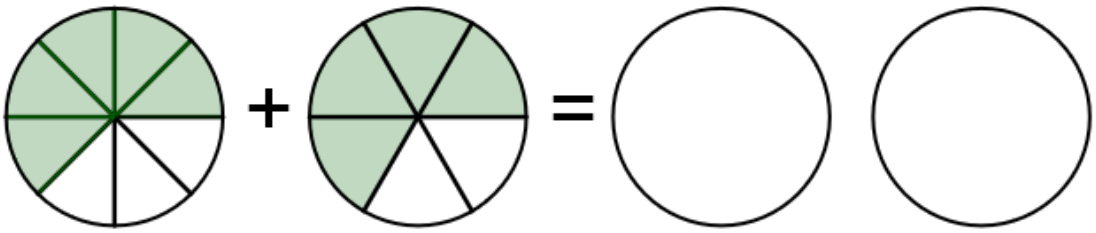

$$\frac{5}{8} + \frac{4}{6} =$$

4.