沙田崇真學校 2017-2018年度
角柱體的摺紙圖樣

姓名：_____(　　) 班別：_____ 日期：_____

這是可以摺成六角柱體的展開圖樣嗎？	
1. 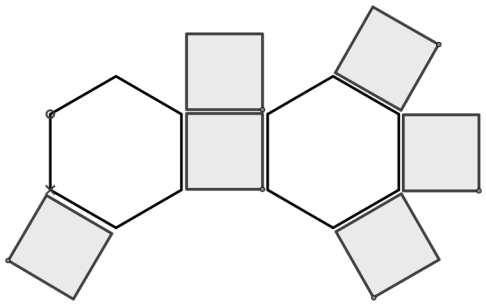	2. 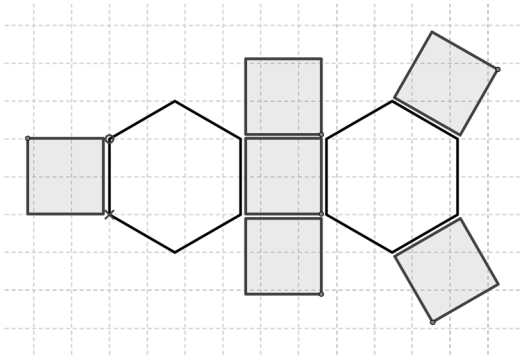

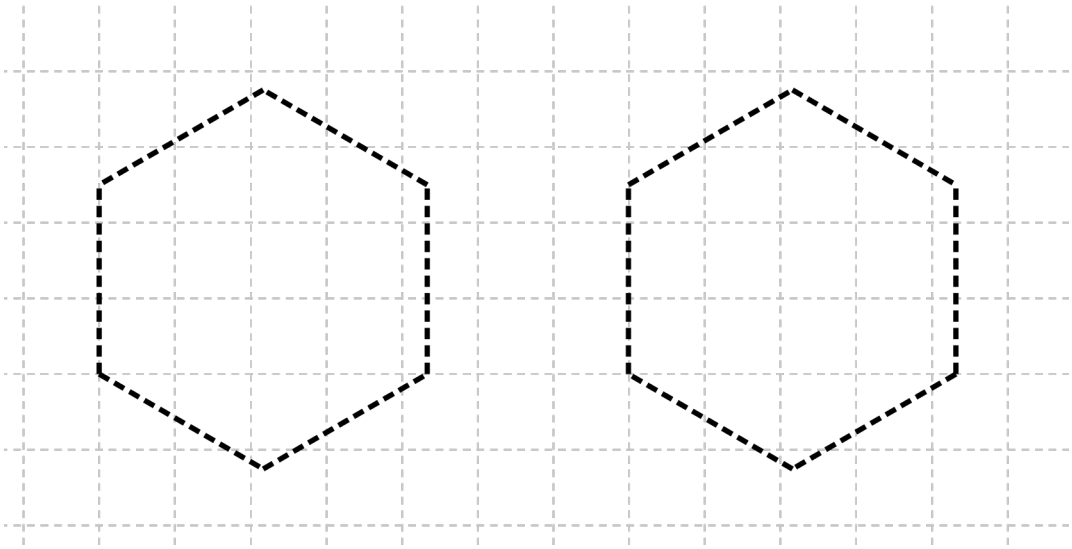

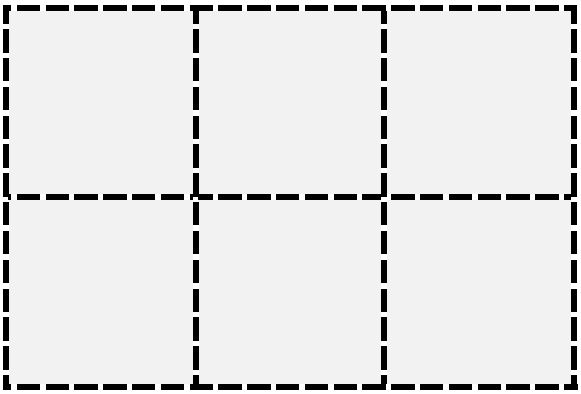

運用下面的六邊形及正方形試試看：

https://www.geogebra.org/m/yKabsCC6