自學活動(五)： 同棱(common Edge)與同頂(common Vertex)

姓名：_____(　　)

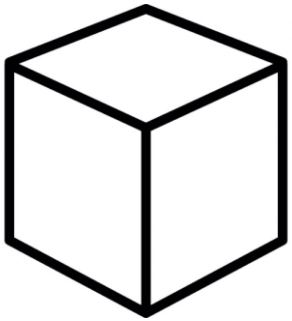

A. 正方體

每一條棱緊貼著 _____ 塊面。

每一個頂點緊貼著 _____ 塊面。

B. 在摺紙圖樣裡找出相同的棱、相同的頂。步驟:

1.

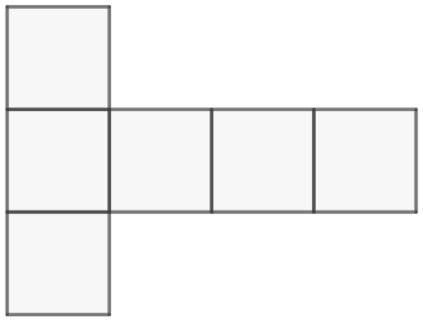

繪畫摺紙圖樣。

2. 把同棱的塗上相同的顏色。

3. 用 1-8 標示八個頂點。

4. 例子:

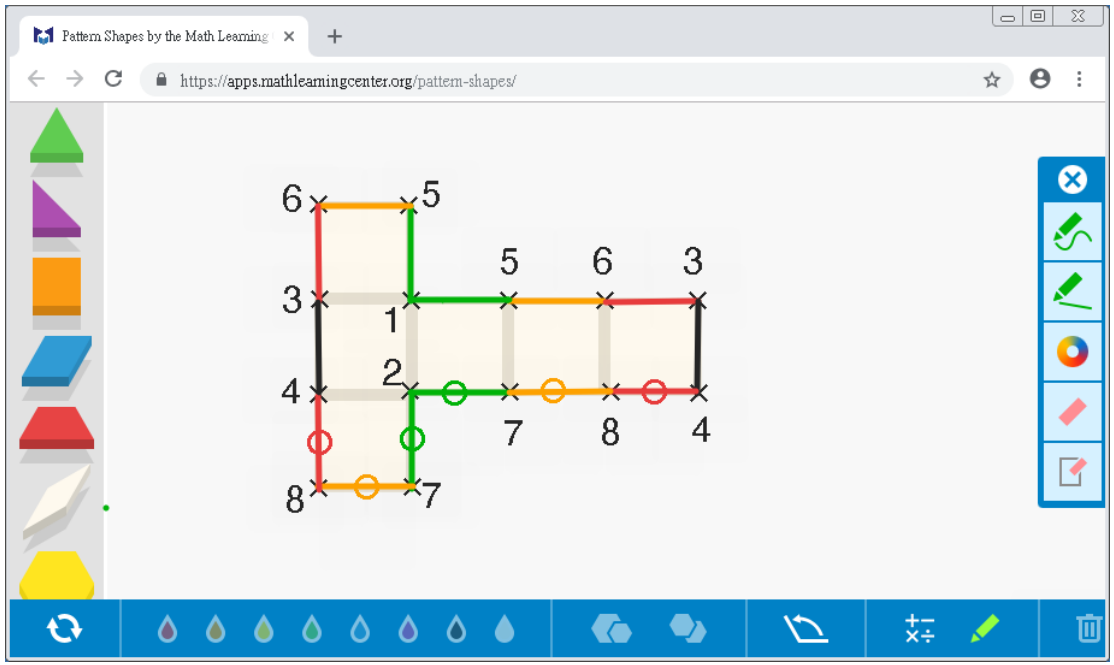

C. 在下列摺紙圖樣裡找出同棱、同頂；依上面的步驟表示。

1.

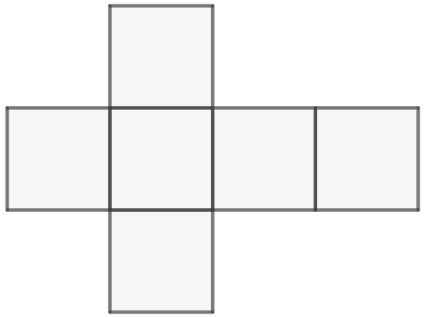

2.

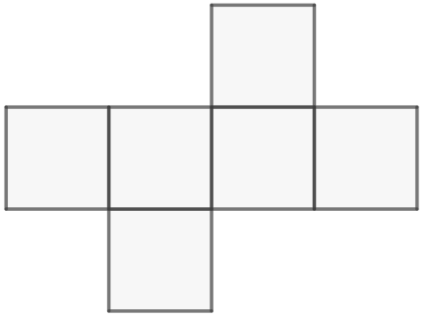

3.

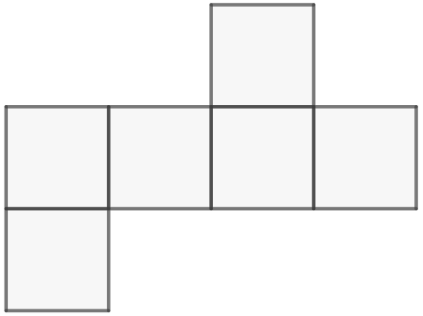

4.

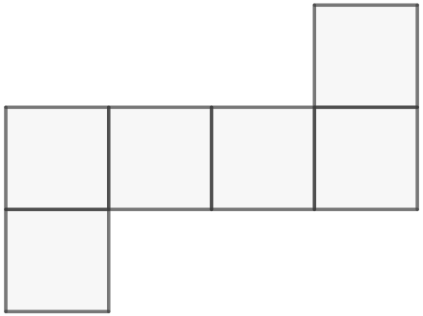

5.

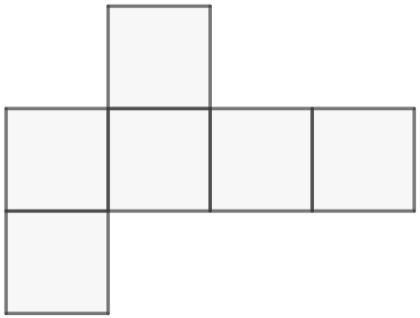

6.

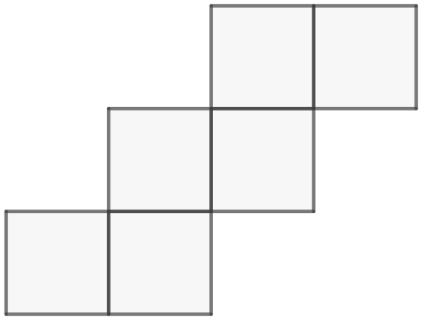

Math Learning Center
https://www.mathlearningcenter.org/resources/apps/pattern-shapes