數學科　工作紙　圖形拼砌

姓名：_____(　　) 班別：_____ 日期：_____

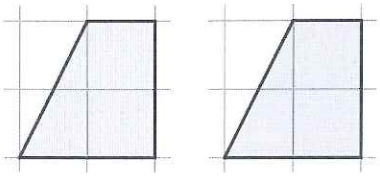

利用 2 個相同直角梯形，可以拼砌出甚麼圖形?

把結果記錄在下面的方格紙上，並寫出拼砌後的圖形名稱。

(1) _____形

(2) _____形

(3) _____形

(4) _____形

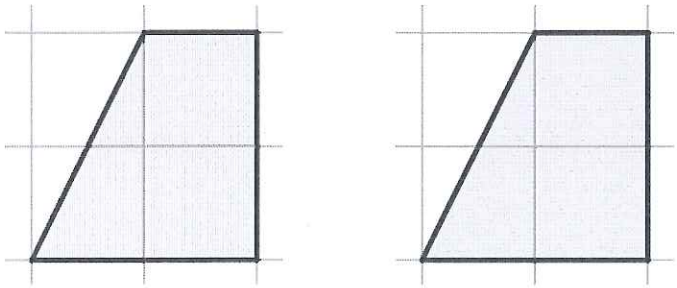

剪出梯形拼砌：

平板拼砌：

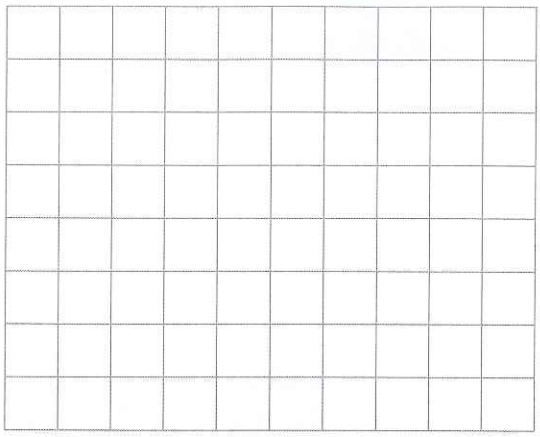

(5) _____形

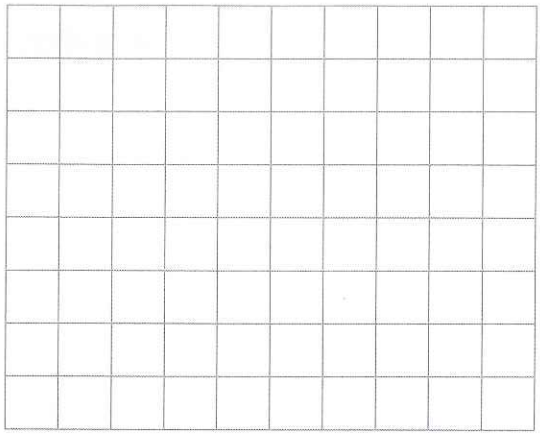

(6) _____形

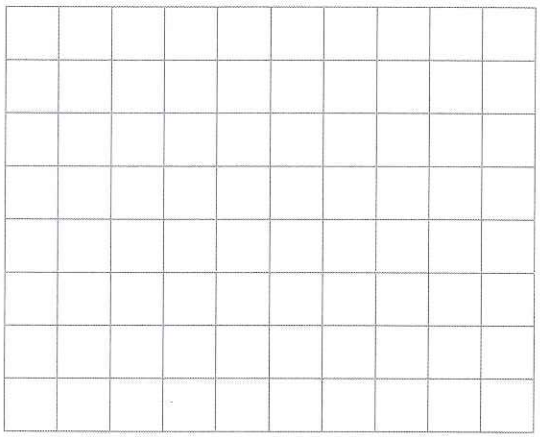

(7) _____形

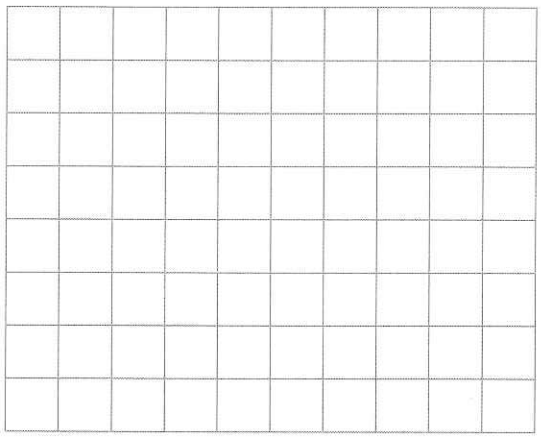

(8) _____形

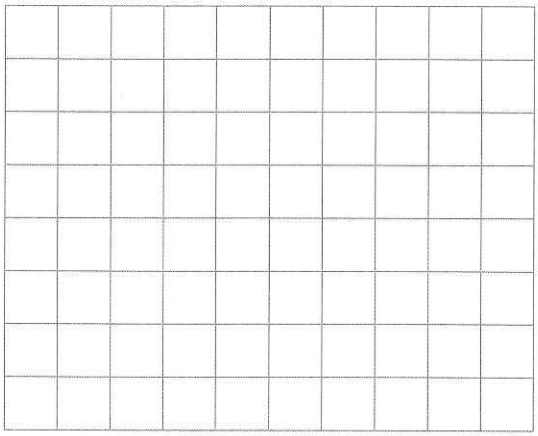

(9) _____形

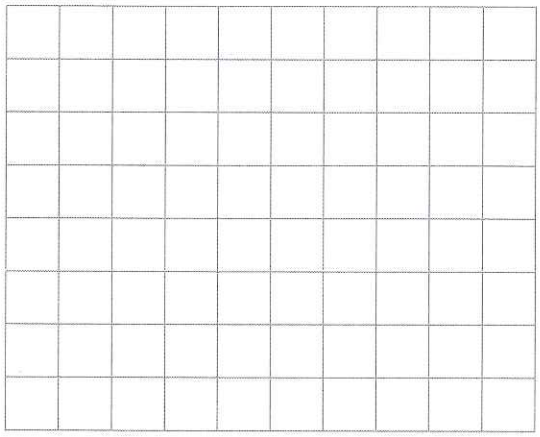

(10) _____形

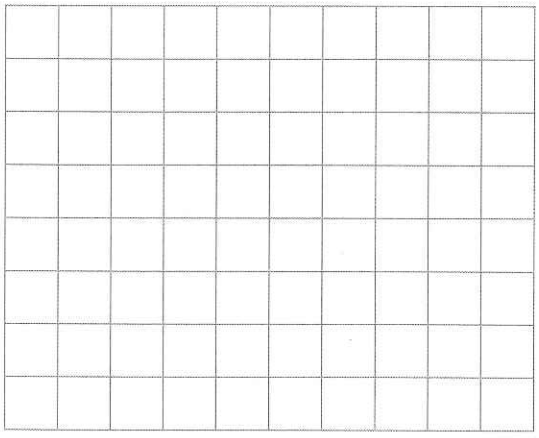

(11) _____形

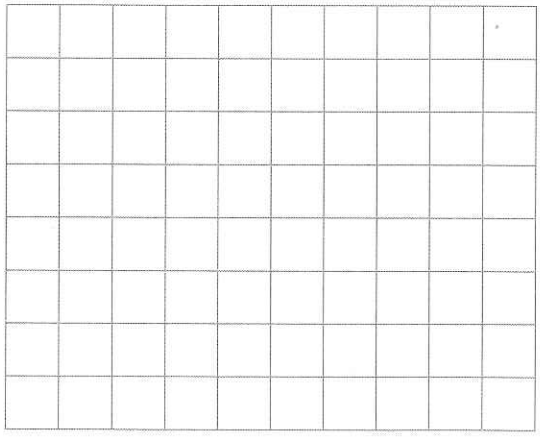

(12) _____形